MamyKit.com
WHICH ONE IS THE LONGEST?

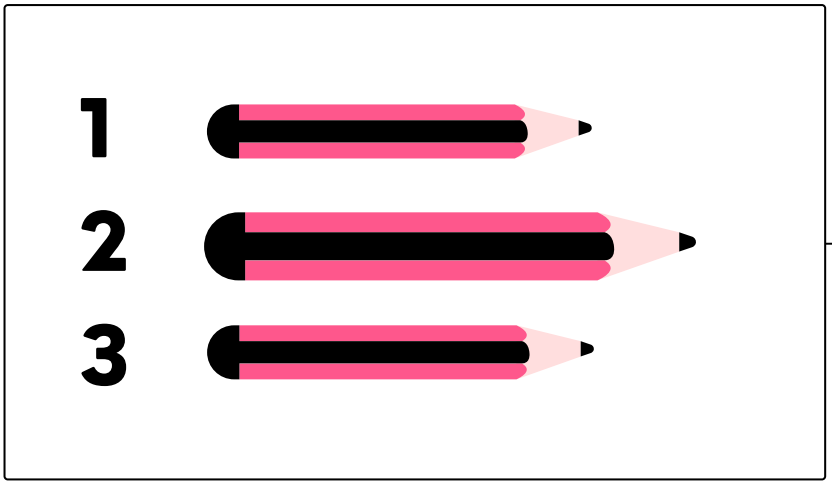

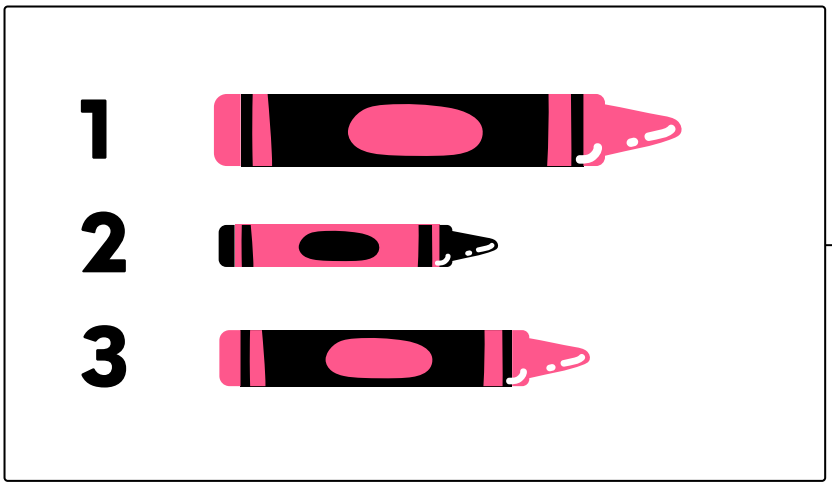

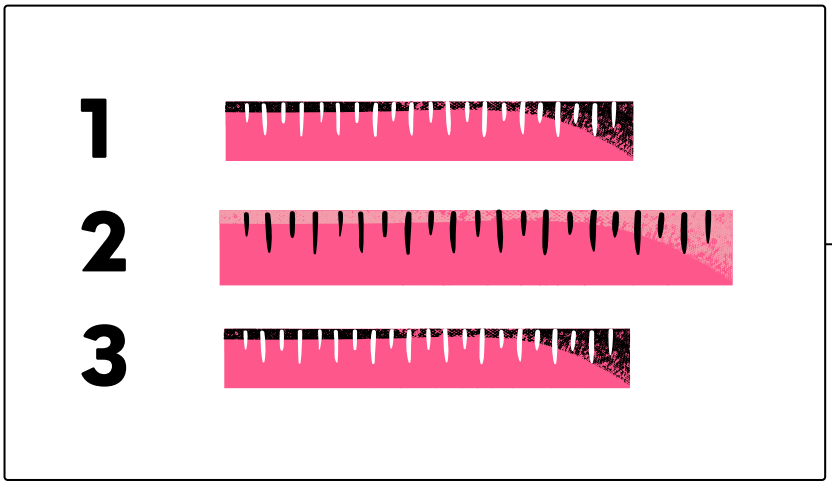

Which of the items below are the longest in each group?
Note the number of the longest item in each set in the box on the right.